CE433 Embedded Devices Spring 2023 midterm exam (100 points)
11:15 am – 12:40 pm
Open book, open notes, open internet
Submit the results (PDF) to yli@fortlewis.edu by 12:40 pm

---

1. Show the UQ16.16 fixed point representation of 25.25 $_{(10)}$. (4 points)

2. Show the floating-point representation of 25.25 $_{(10)}$ (half precision). (4 points)

3. Show the floating-point representation of -25.25 $_{(10)}$ (half precision). (4 points)

4. Show the process of floating point addition of the following operation. (4 points)

(a) 21.125 + 6.5

5. Which 'z' has the new x and y values if the following two blocks are being executed separately and only once? (4 points)

```
always @(posedge clk)
begin
        x=a|b;
        y=a&b;
        z=x|y;
end

always @(posedge clk)
begin
        x<=a|b;
        y<=a&b;
        z<=x|y;
end

```

6. Write a Verilog module for the 3:1 multiplexer that uses the '?:' operator. The 3:1 multiplexer has 3 input lines, 2 select lines and an output line. Write a testbench and run a simulation to verify the logic. (10 points)

7.

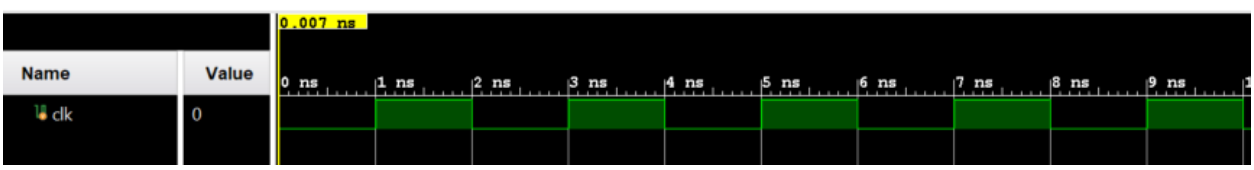

Make a 2 ns period clock waveform. Show the code and the simulation results for credits. (10 points)

8.

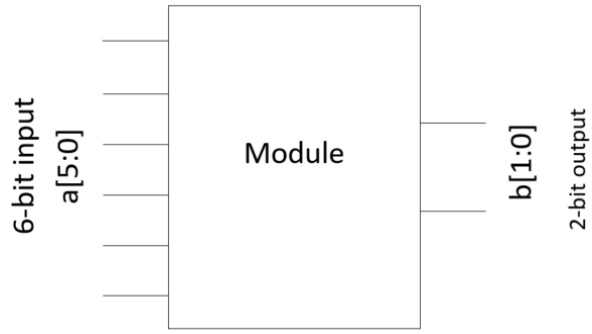

Design a module which has a 6-bit input bus. The module checks if there are even number of one's or odd number of one's in the input. The two output bits shows output =10 when it's even, shows output = 01 when it's odd. Show simulation results that displays both outputs. (30 points)

A similar simulation result as follows:

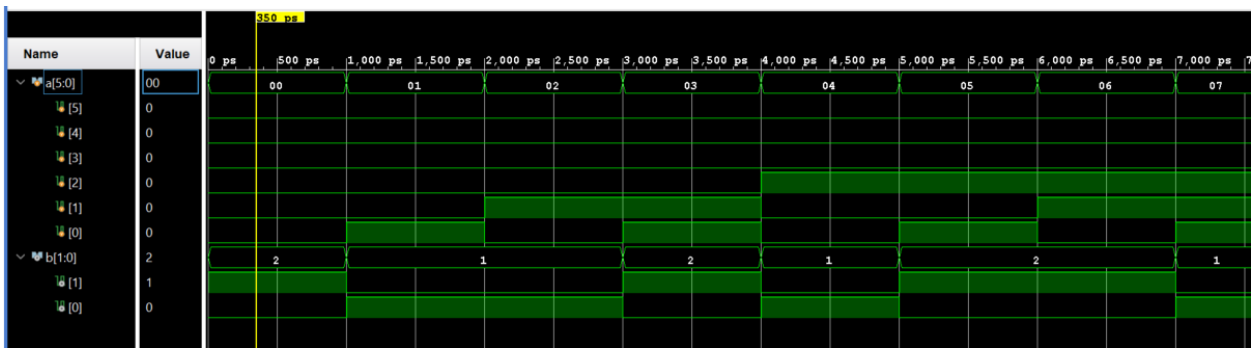

9.

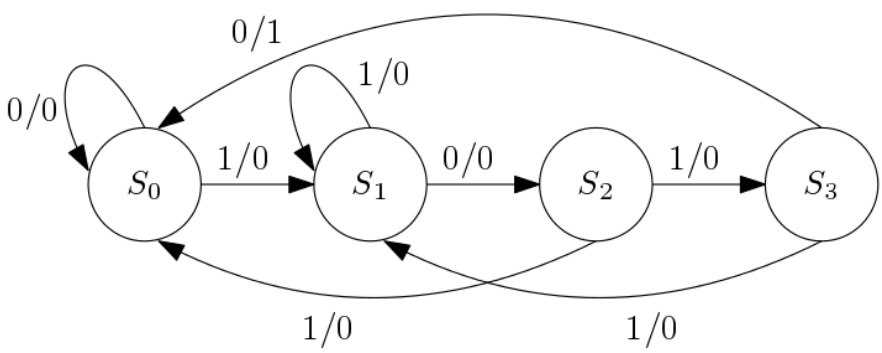

Refer to the Sequential Circuit tutorial, Section 3. Use the behavioral form to create a module for the following state diagram. Design the testbench to verify the logic. Show simulation results for credits. (30 points)